Favourite Fruit Pictogram

Which type of fruit will be the most popular?

	1	2	3	4	5	6	7	8
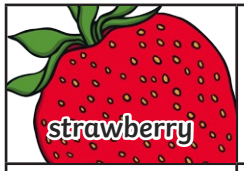								
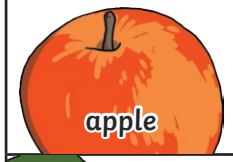								
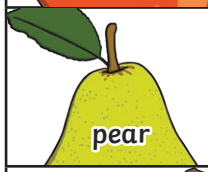								
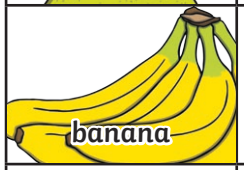								
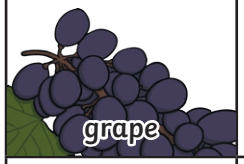								
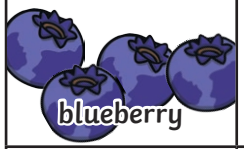								
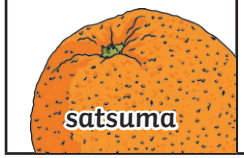								

visit twinkl.com

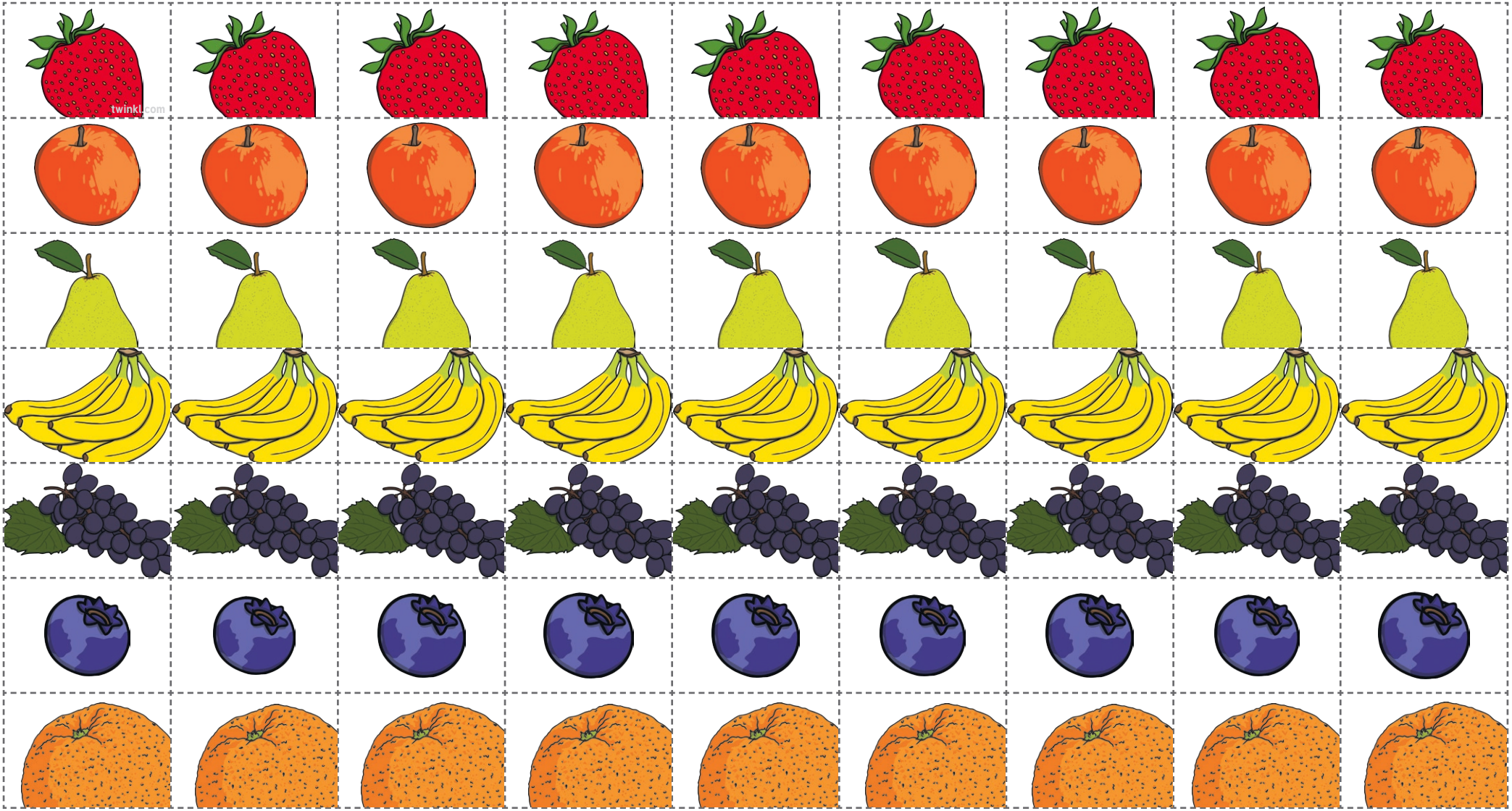
twinkl.com